Practice Set 57

SRB 22–24 48 49

Write all of your answers on a separate sheet of paper.

Write both a fraction and a mixed number to match each picture.

1.

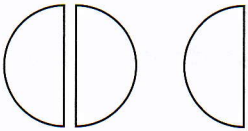

2.

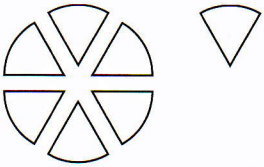

3.

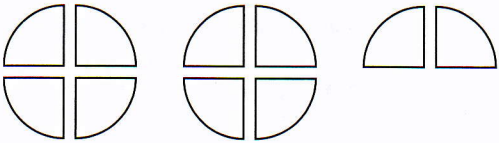

Find the missing number for each Fact Triangle. Then write the fact family for that triangle.

4.

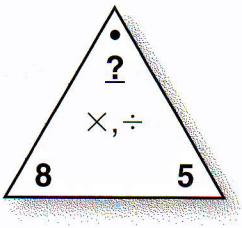

5.

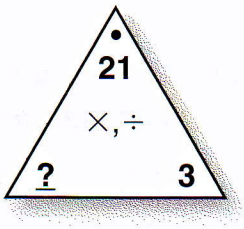

6.

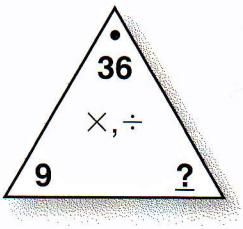

7.

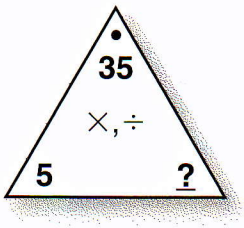